Week 2: + and –

Make sure you have a pencil and paper ready to help you solve the following addition and subtraction problems. (Answers included in a separate document to check once you have finished).

1. 28547 + 3986
2. 14582 – 9039
3. 3.75 – 0.951
4. 0.637 + 8.44

Q5.

$$\begin{array}{r} 3\,4\,7\,\square \\ +\,1\,\square\,7\,5 \\ \hline 5\,0\,5\,1 \\ \hline \end{array}$$

2 marks

Q6.

Circle the **two** numbers which add up to **1**

0.1 0.65 0.99 0.45 0.35

1 mark

Q7.

Chen and Megan each buy a sandwich.

Chen gets 5p change from £2

Megan gets £2.25 change from £5

How much **more** does Megan pay than Chen?

Show your method

2 marks

Q8.

Write in what the missing numbers could be.

170 + ☐ = 220 – ☐

1 mark

Q9.

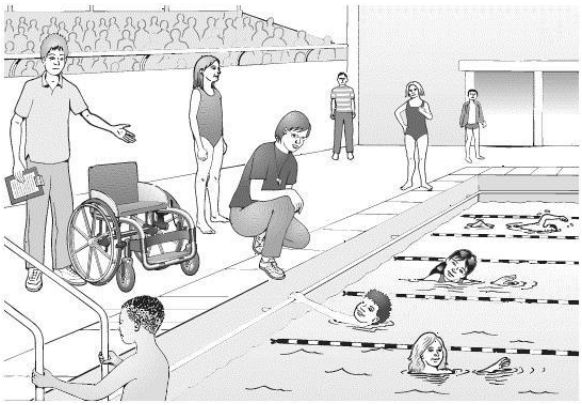

Emily, Ben and Nisha take part in a sponsored swim to collect money for charity.

Emily collects £2.75 **more** than Nisha.

Ben collects £15

Nisha collects £7 **less** than Ben.

Altogether how much money do the three children collect?

Show your method

£

2 marks

Q10.

Liam has two different sizes of rectangle.

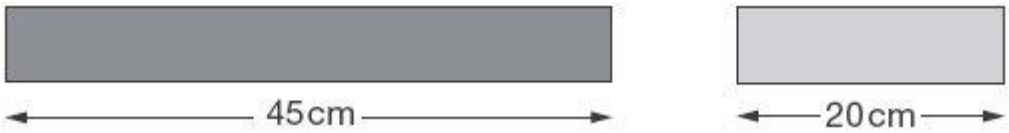

He makes this pattern with them.

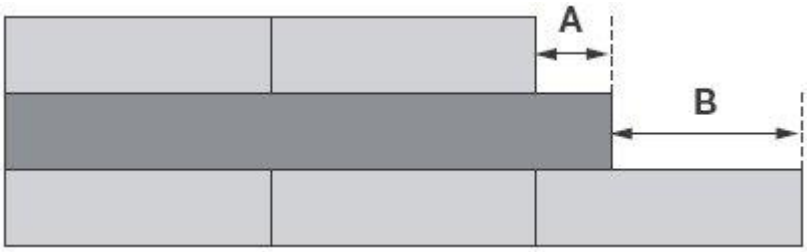

Not actual size

Calculate the lengths of **A** and **B**.

A = cm

1 mark

B = cm

1 mark